# Algebra Puzzle Grids

Each picture represents a number. Each line (vertical and horizontal) is added up to get the numbers in the blank squares. Hint: In the first puzzle, I would start with the column of dogs, 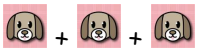 = 27.

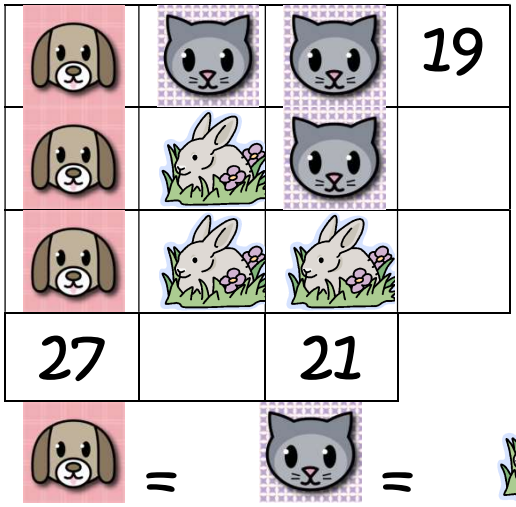


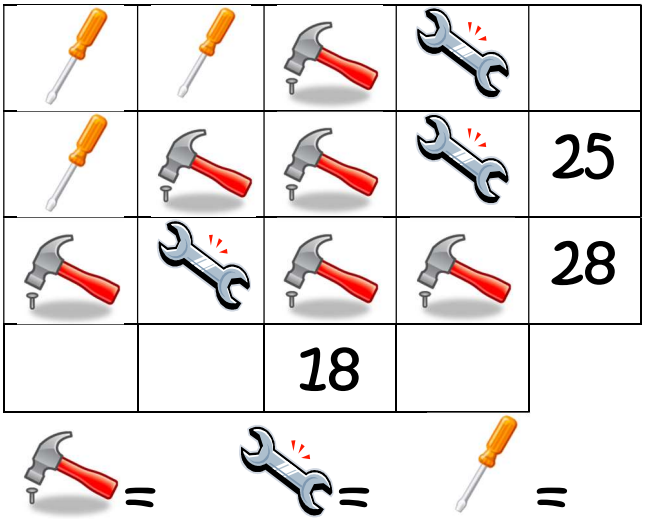


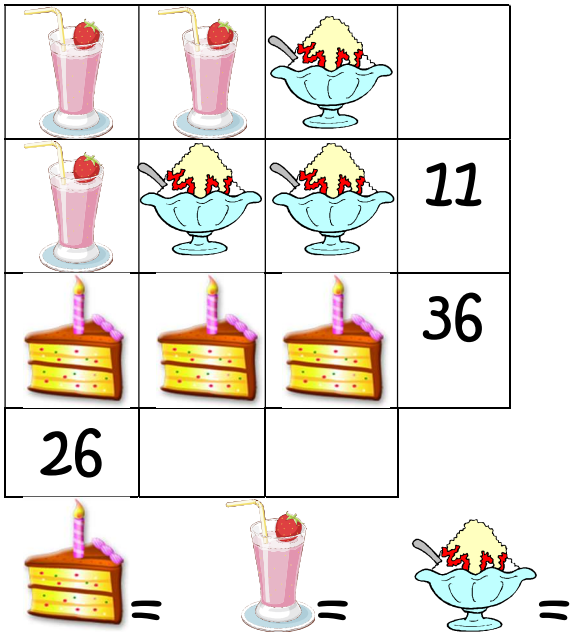


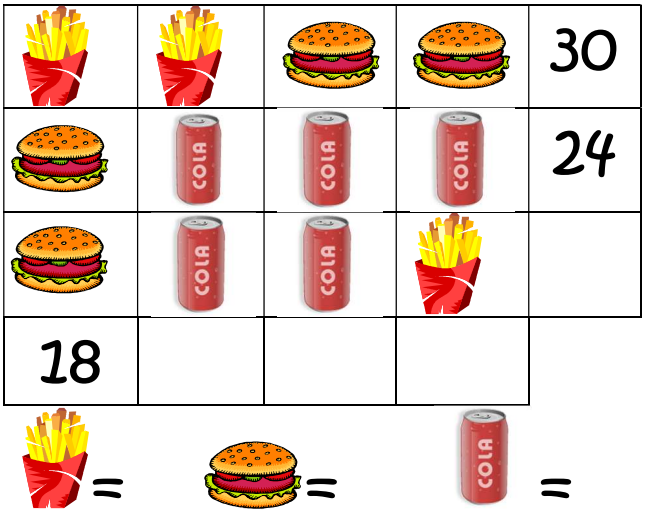


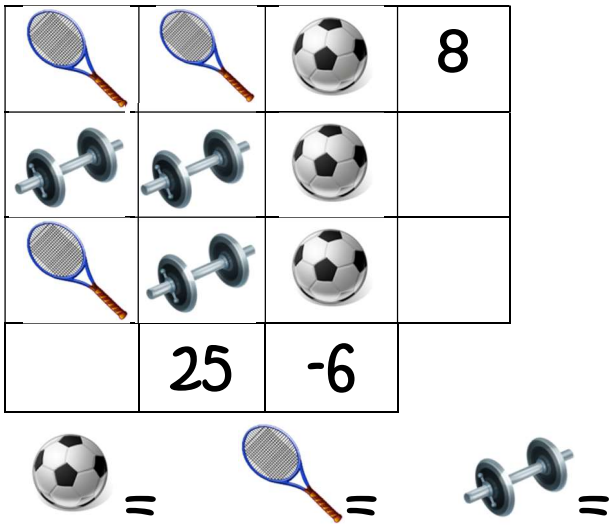


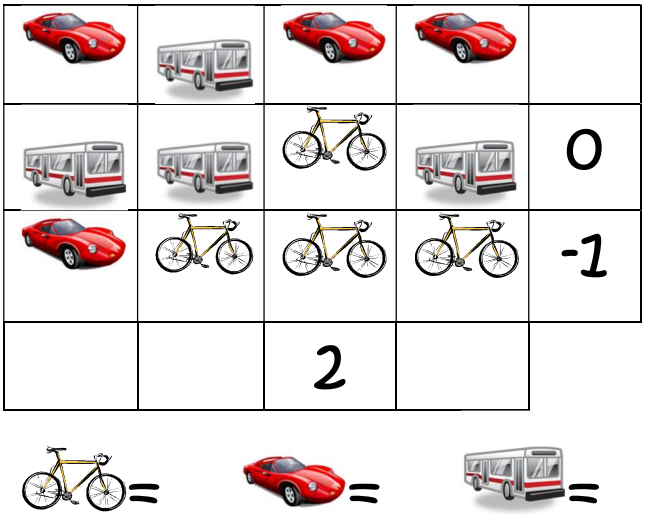

# Solutions

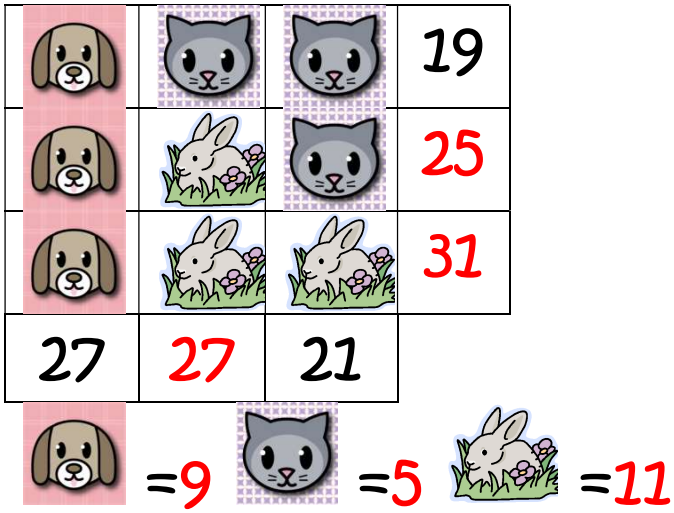
19
25
31
27
27
21
=9
=5
=11

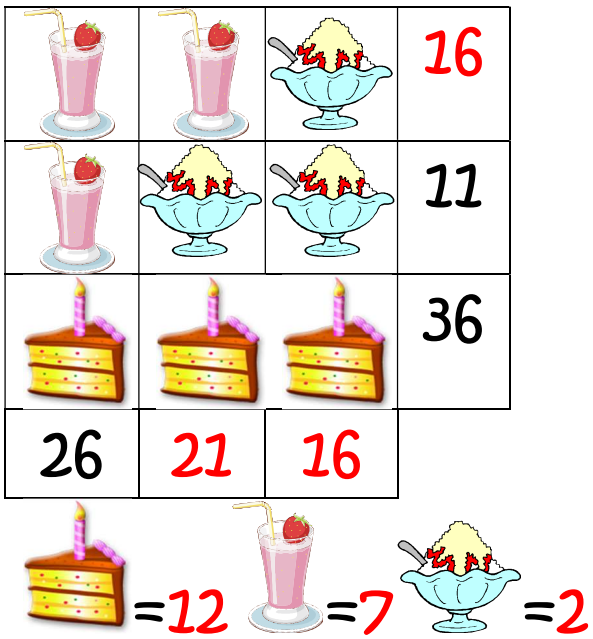
16
11
36
26
21
16
=12
=7
=2

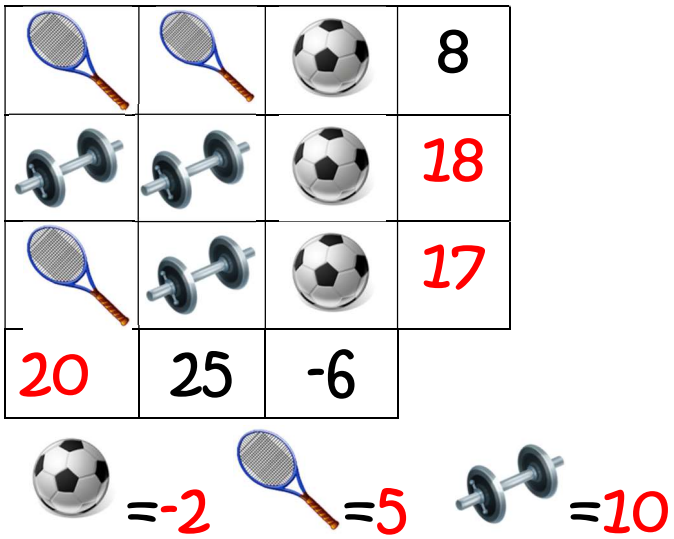
8
18
17
20
25
-6
=-2
=5
=10

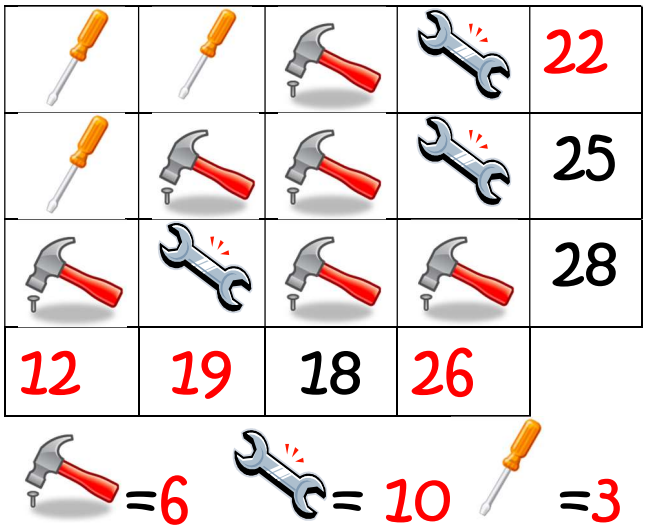
22
25
28
12
19
18
26
=6
= 10
=3

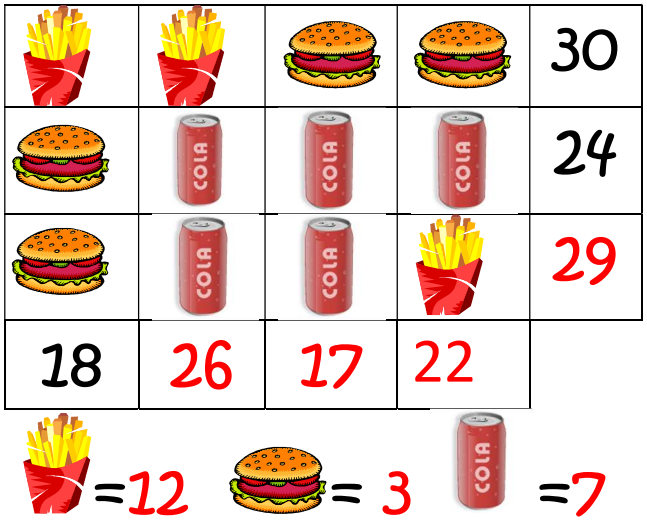
30
24
29
18
26
17
22
COLA
=12
= 3
=7

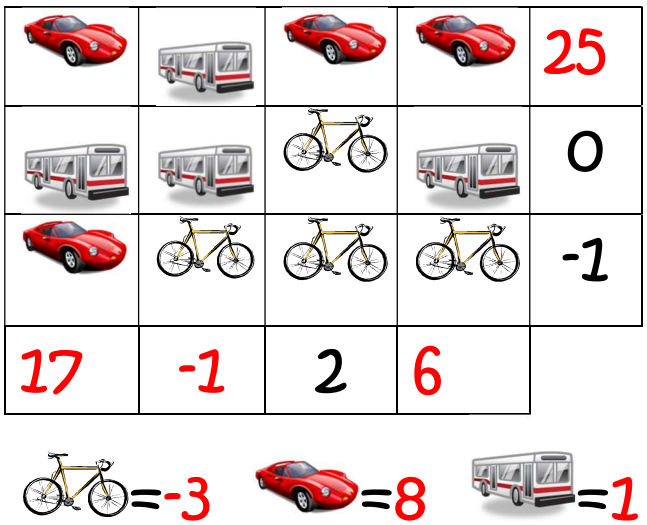
25
0
-1
17
-1
2
6
=-3
=8
=1